# Telling the Time to Half-Past

Underneath each clock, write the time shown.

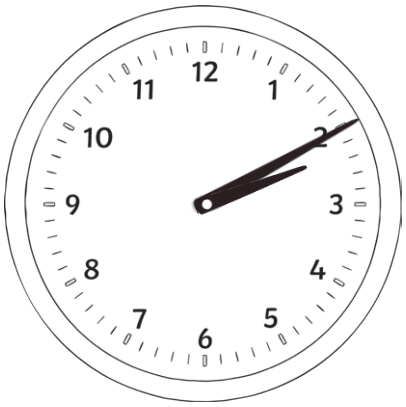

E.g. 10 minutes past 2.

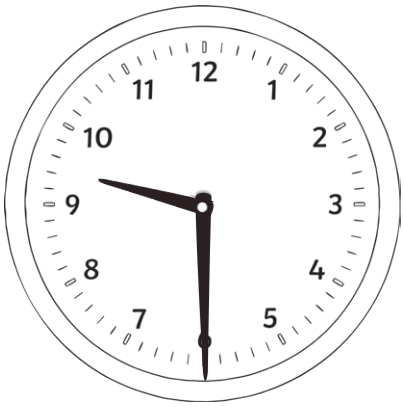

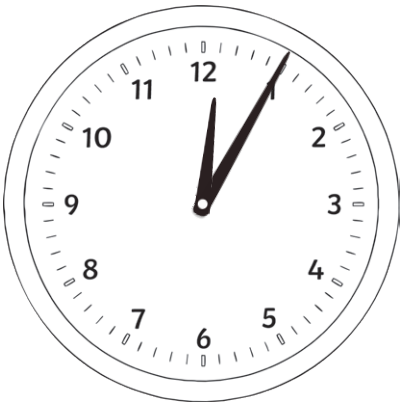

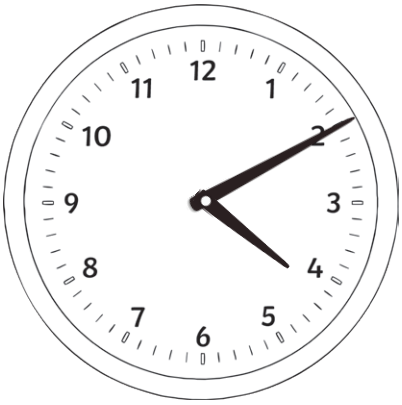

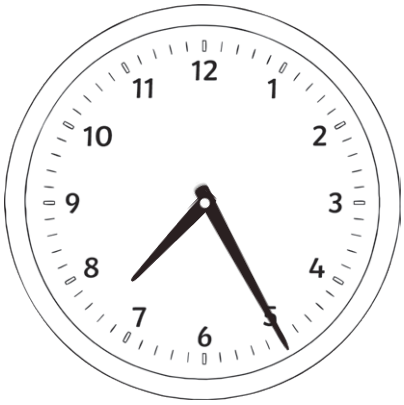

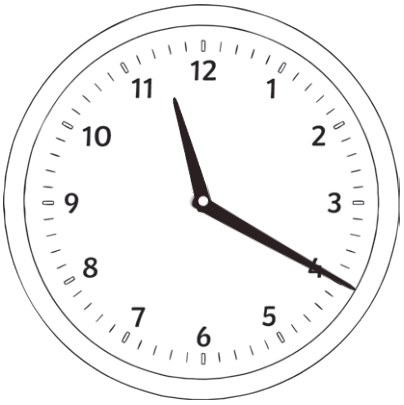

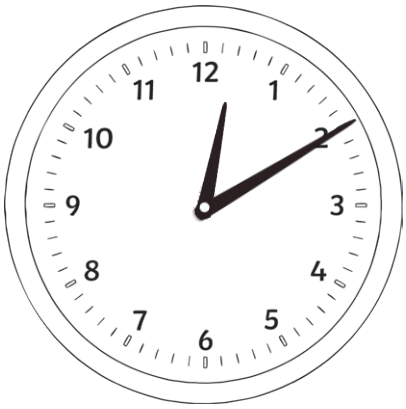

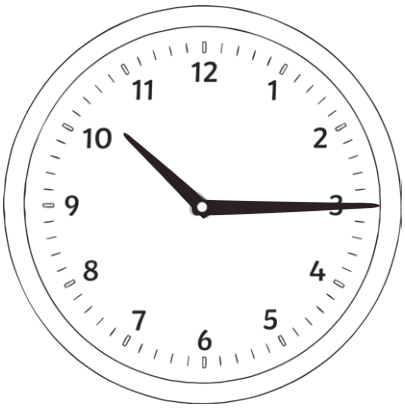

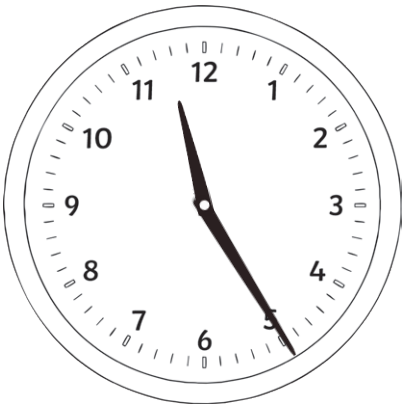

# Telling the Time Half-Past Onwards

Underneath each clock, write the time shown.

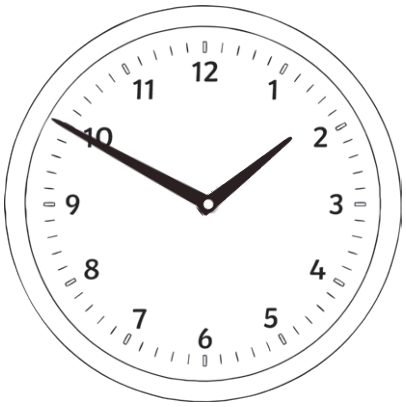

E.g. 10 minutes to 2.

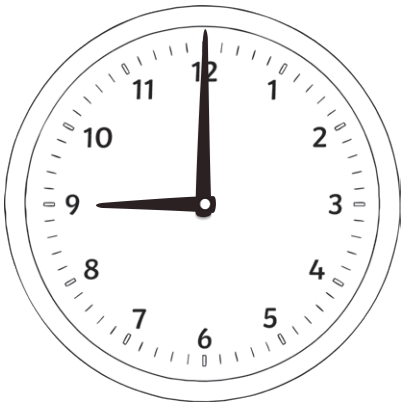

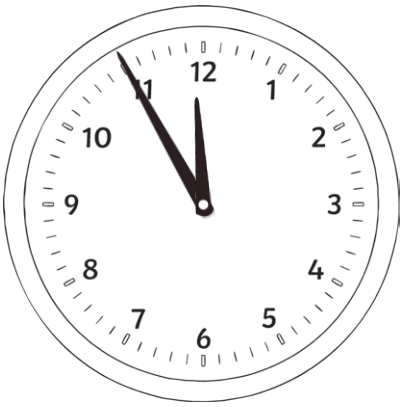

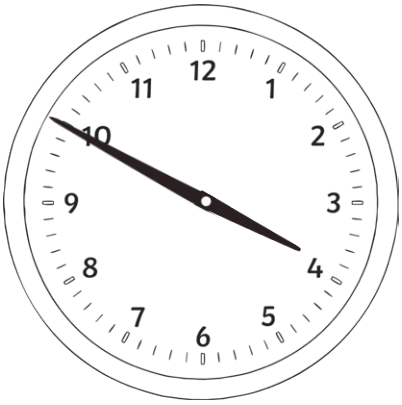

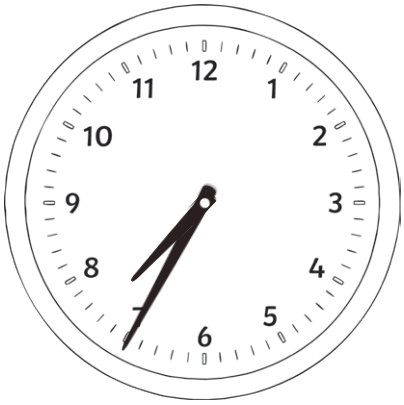

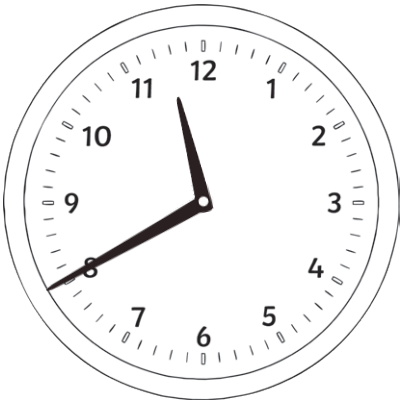

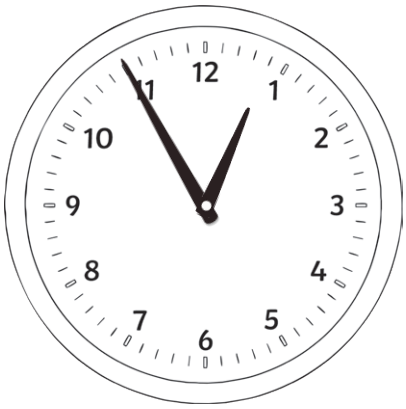

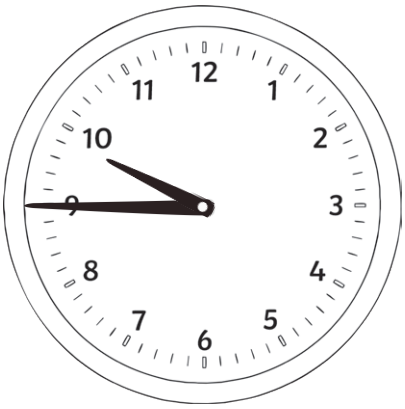

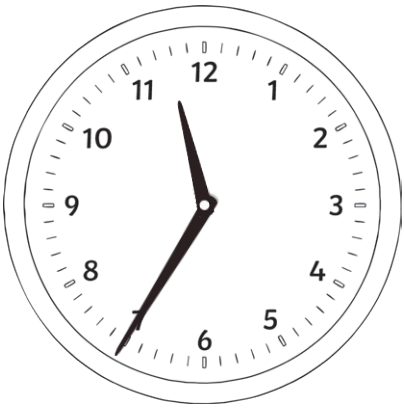

# Telling the Time to Half-Past Answers

Underneath each clock, write the time shown.

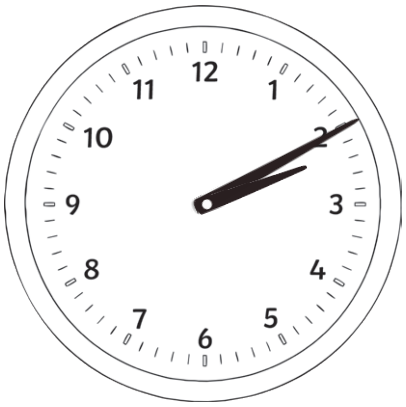

E.g. 10 minutes past 2.

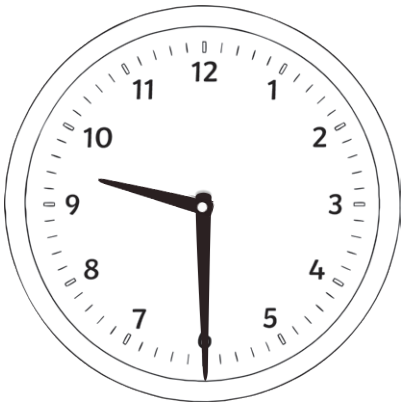

**Half past 9.**

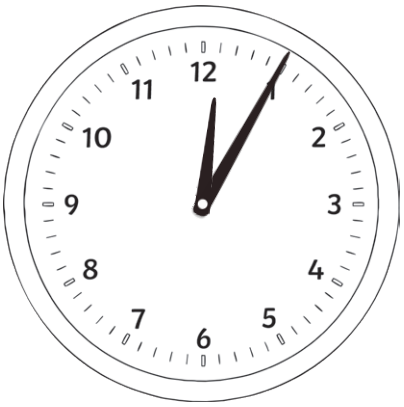

**5 minutes past 12.**

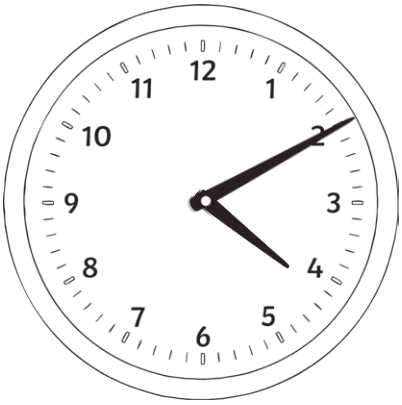

**10 minutes past 4.**

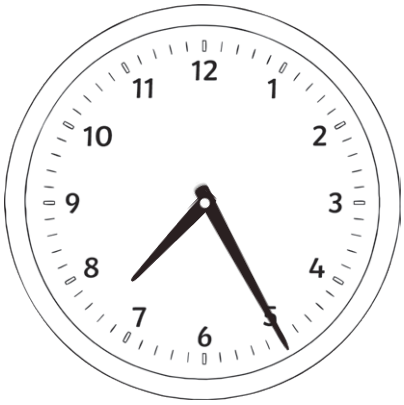

**25 minutes past 7.**

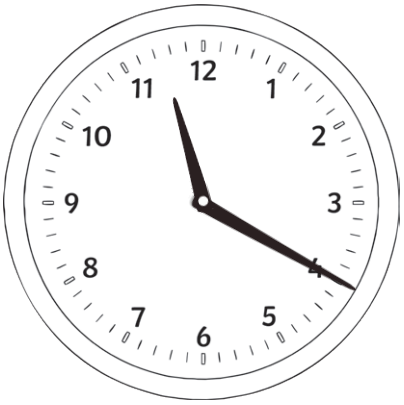

**20 minutes past 11.**

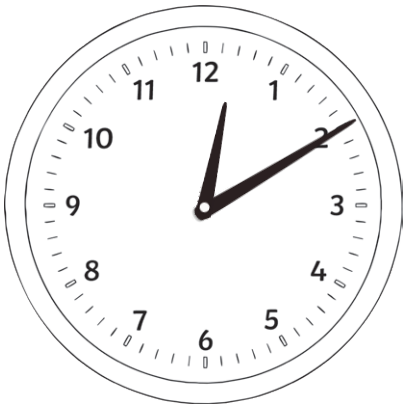

**10 minutes past 12.**

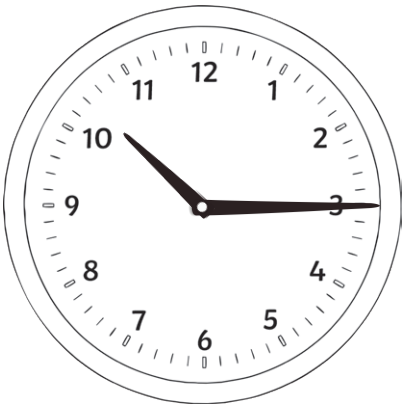

**Quarter past 10.**

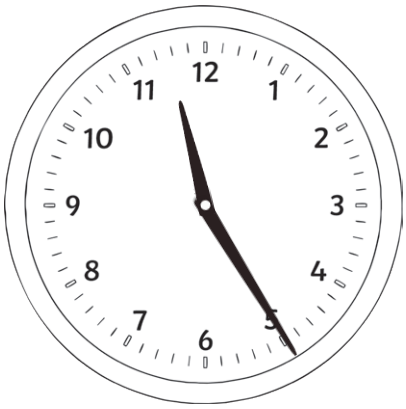

**25 minutes past 11.**

# Telling the Time Half-Past Onwards Answers

Underneath each clock, write the time shown.

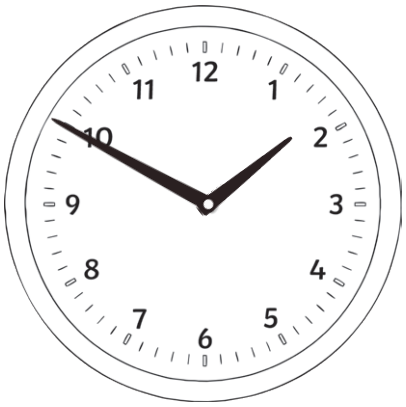

E.g. 10 minutes to 2.

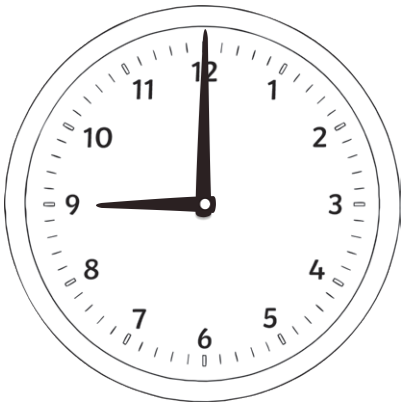

**9 o'clock.**

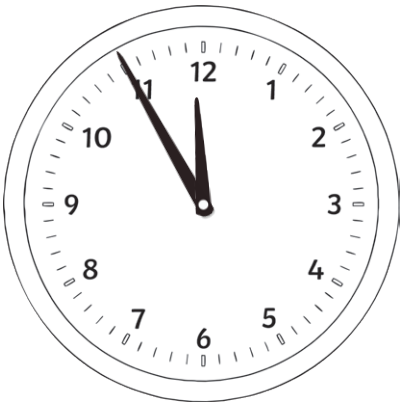

**5 minutes to 12.**

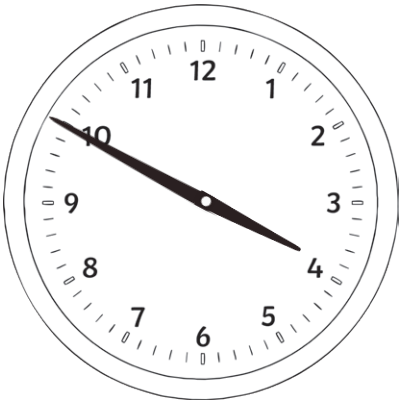

**10 minutes to 4.**

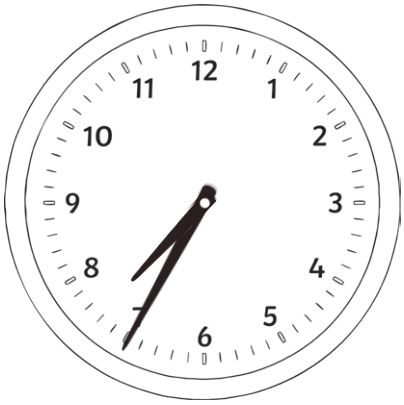

**25 minutes to 8.**

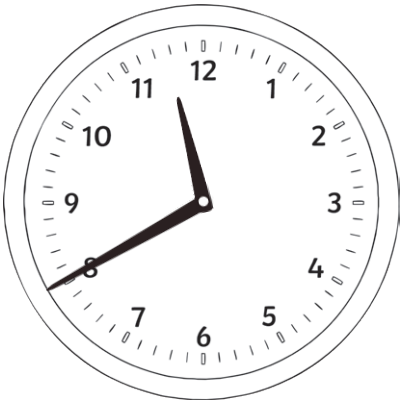

**20 minutes to 12.**

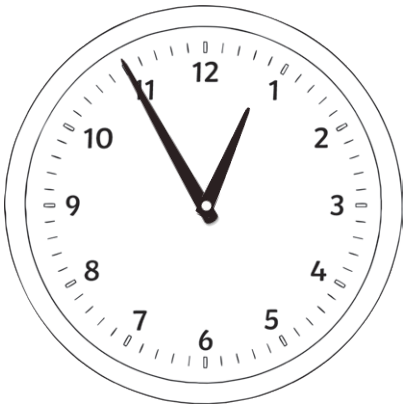

**5 minutes to 1.**

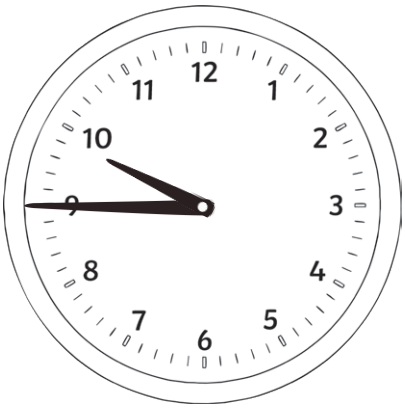

**Quarter to 10.**

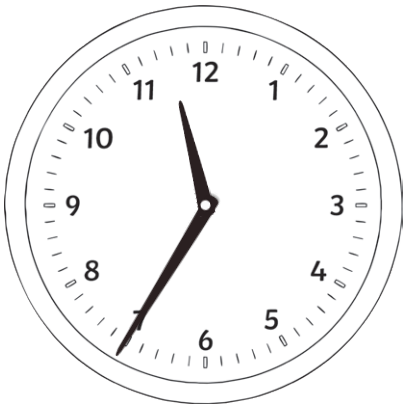

**25 minutes to 12.**